KESİRLER

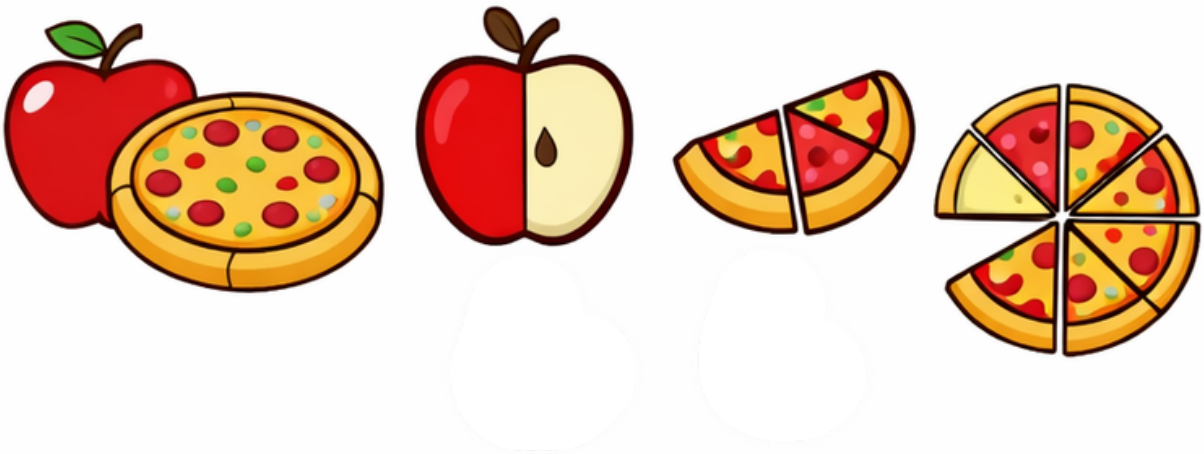

BÜTÜN

YARIM

ÇEYREK

@huseyin.ogretmenn

huseyinogretmenn.com

KESİRLER

✳ Bir nesnenin eş parçalara ayrılmış hâline kesir denir.

✳ Parçalar eşit olmalıdır.

BÜTÜN:

Parçalanmamış, tam olan şeylere denir.

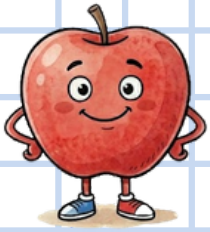

Örnek: Bir elmanın tamamı

YARIM:

✳ Bir bütünün 2 eş parçaya bölünmüş hâlidir.

✳ Bu parçalardan her biri yarımdır

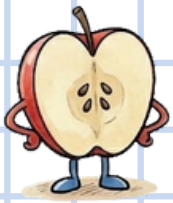

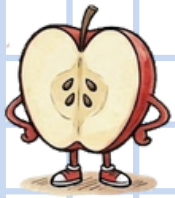

Örnek: Elmanın yarısı

ÇEYREK:

✳ Bir bütünün 4 eş parçaya bölünmüş hâlidir.

✳ Bu parçalardan her biri çeyrektir.

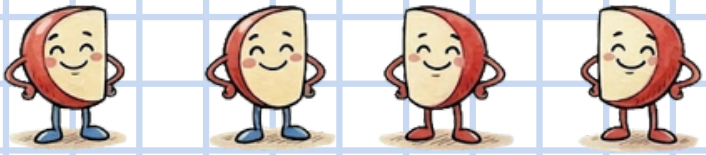

Örnek: Pizzanın çeyreği

Deftere Yapıştırma Etkinliği

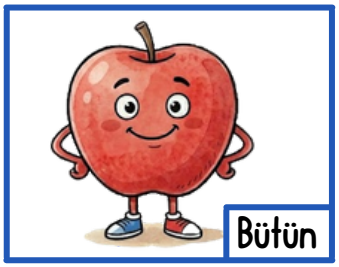

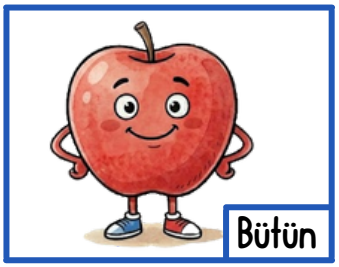

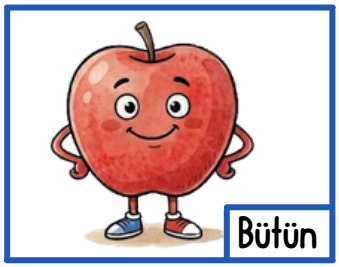

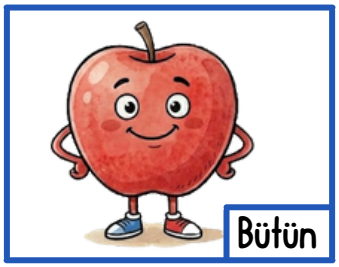

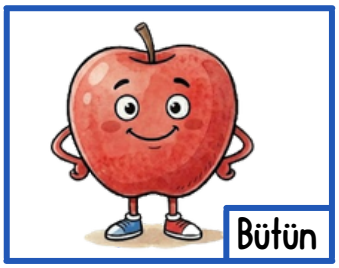

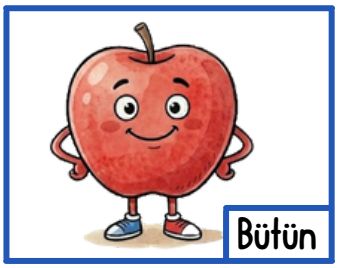

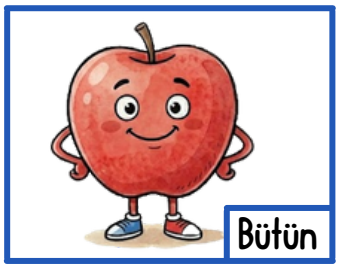

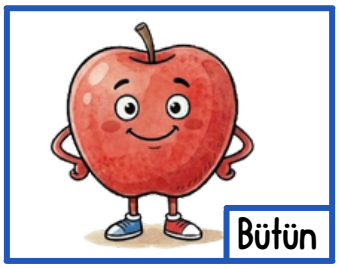

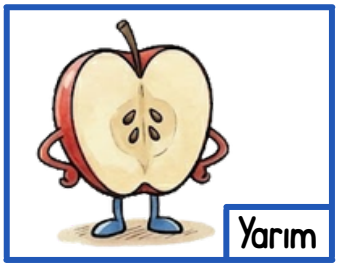

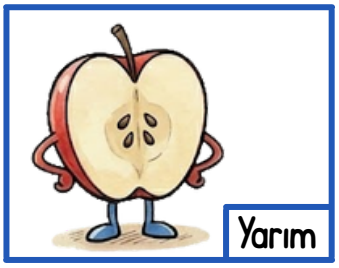

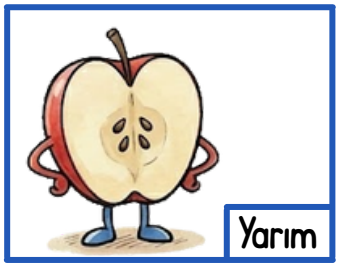

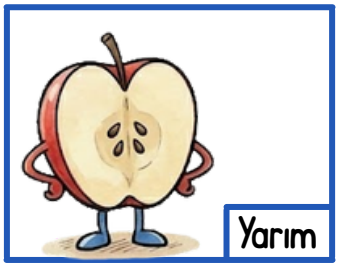

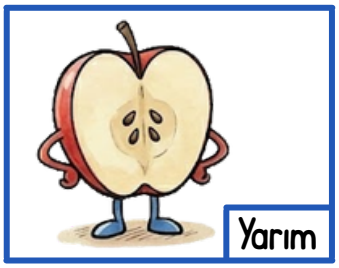

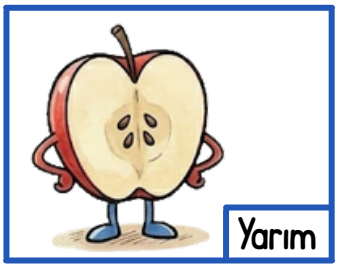

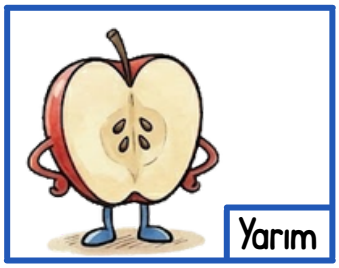

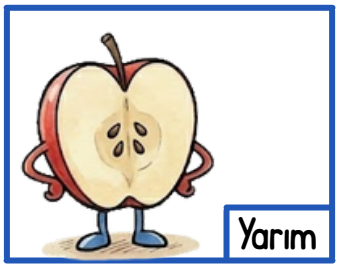

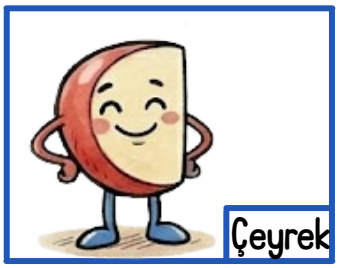

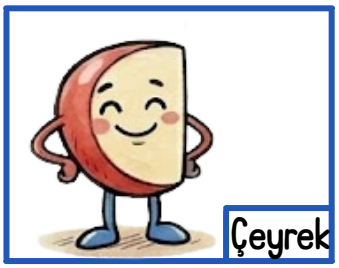

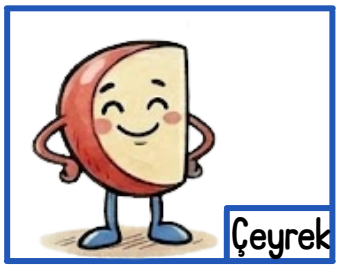

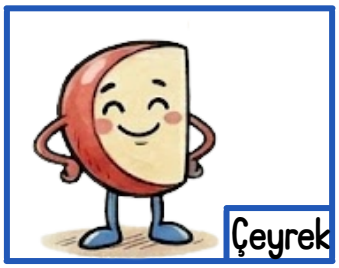

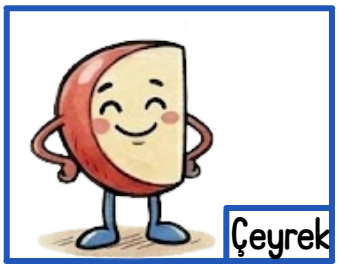

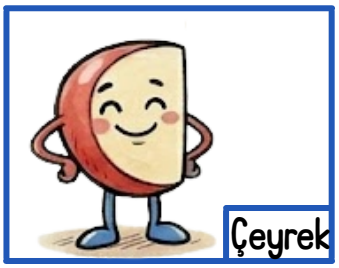

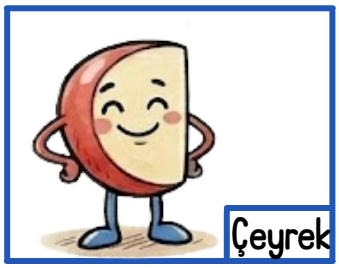

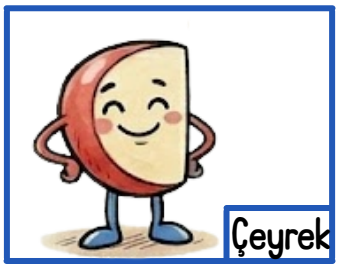

Deftere Yapıştırma Etkinliği

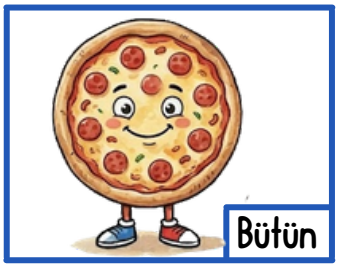

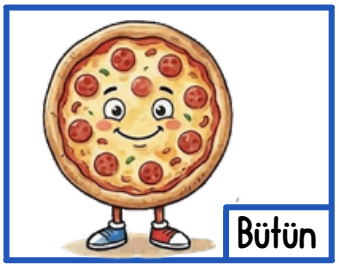

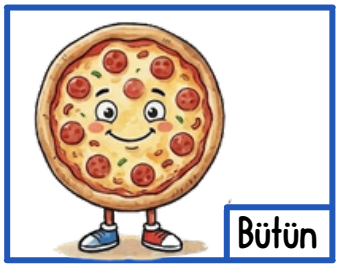

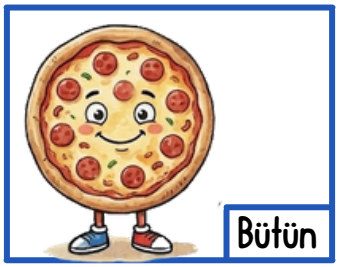

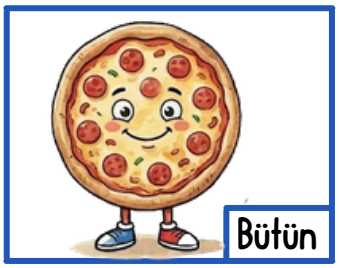

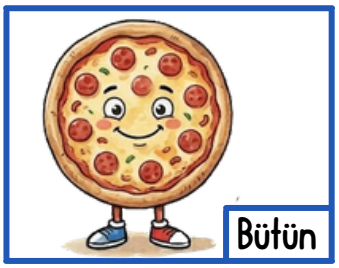

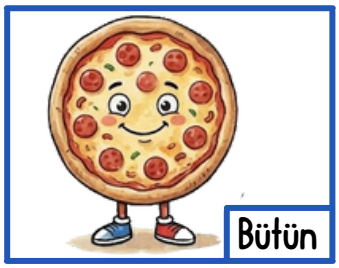

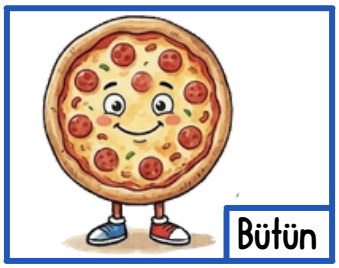

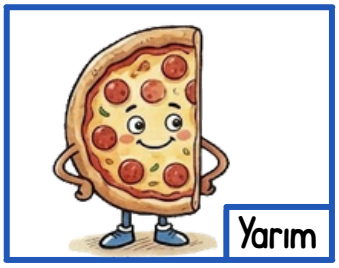

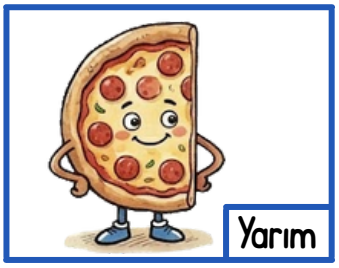

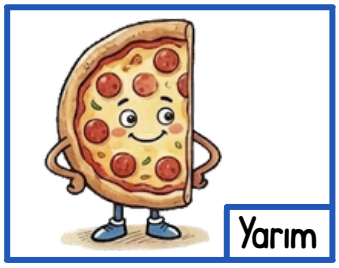

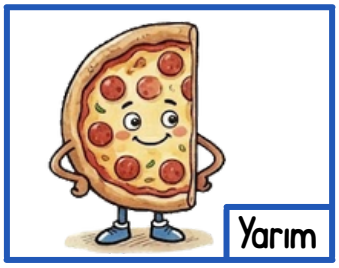

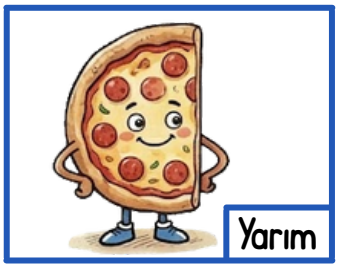

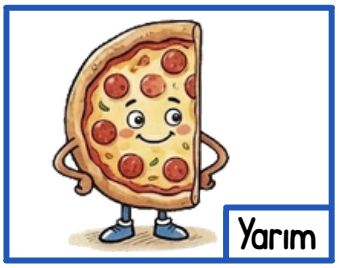

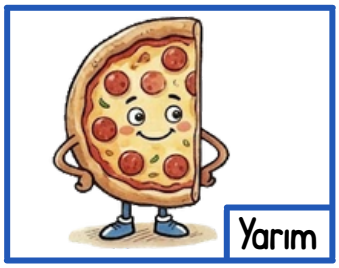

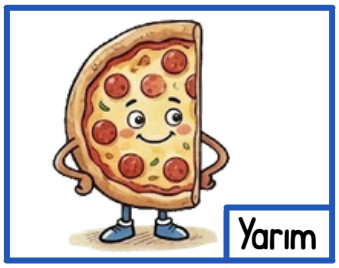

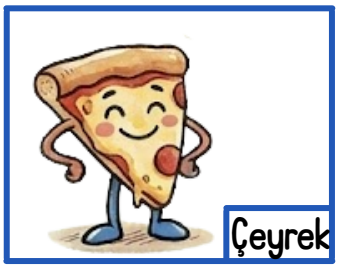

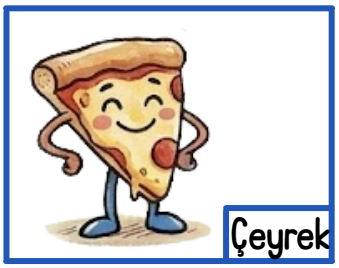

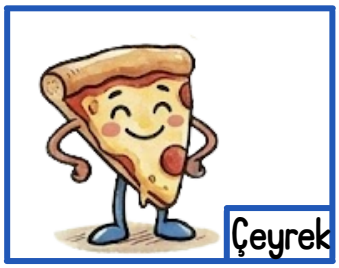

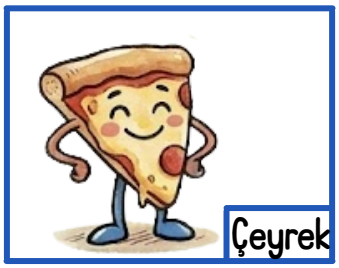

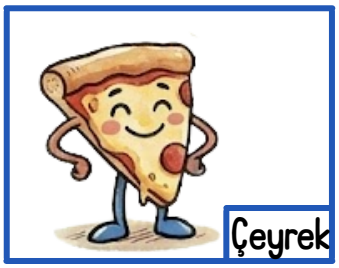

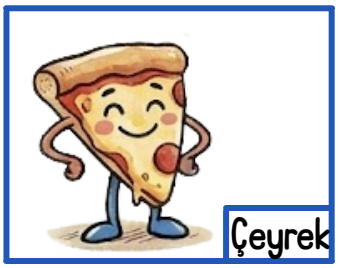

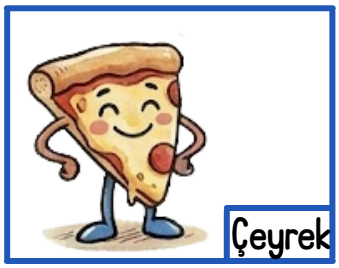

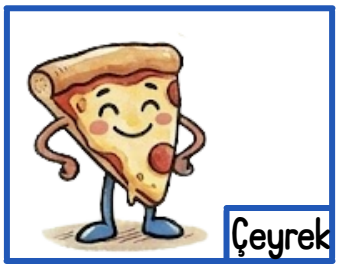

KESİRLER

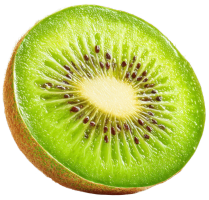

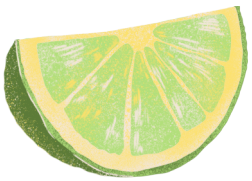

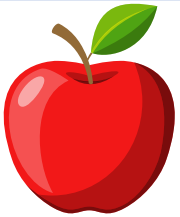

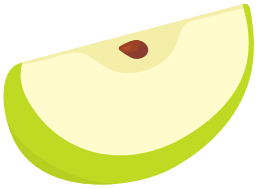

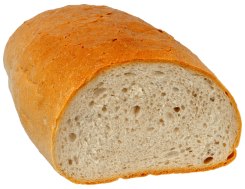

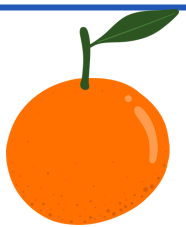

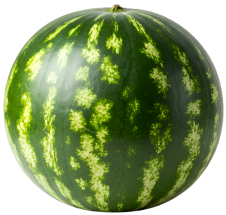

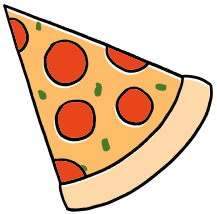

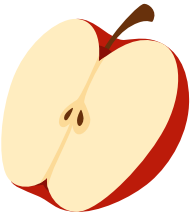

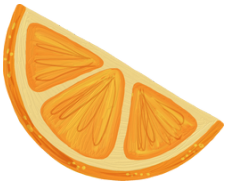

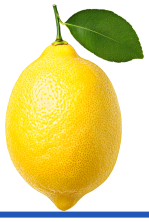

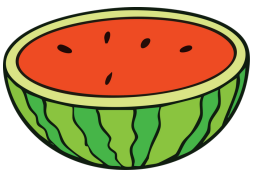

Aşağıdaki görselleri inceleyiniz. Bütün, yarım ve çeyrek olan görselleri belirtiniz.

KESİRLER

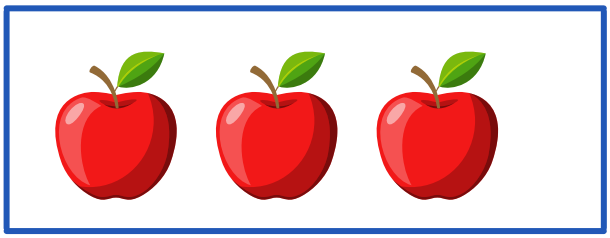

Aşağıda verilen noktalı yerleri istenilen bilgilere göre doldurunuz.

- 3 bütün elma..... yarım elma eder.
- 3 bütün elma..... çeyrek elma eder.

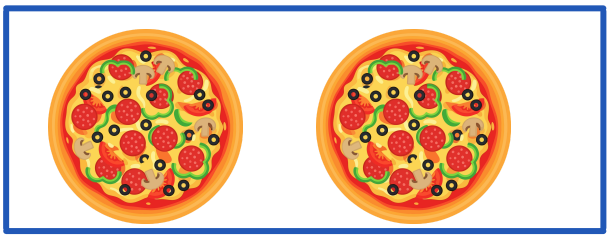

- 2 bütün pizza..... yarım pizza eder.
- 2 bütün pizza..... çeyrek pizza eder.

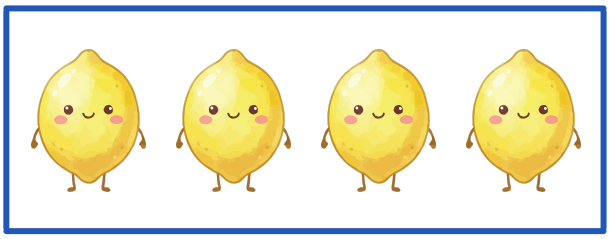

- 4 bütün limon..... yarım limon eder.
- 4 bütün limon..... çeyrek limon eder.

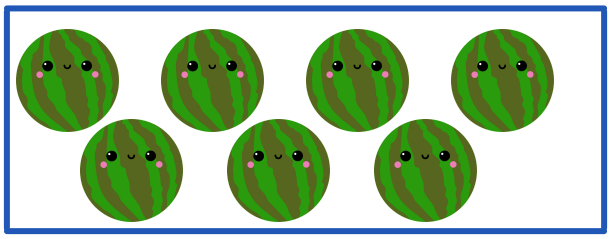

- 7 bütün karpuz..... yarım karpuz eder.
- 7 bütün karpuz..... çeyrek karpuz eder.

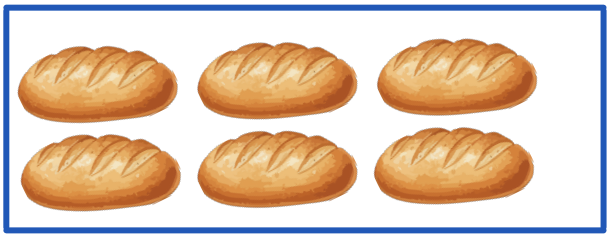

- 6 bütün ekmek.....yarım ekmek eder.
- 6 bütün ekmek.....çeyrek ekmek eder.

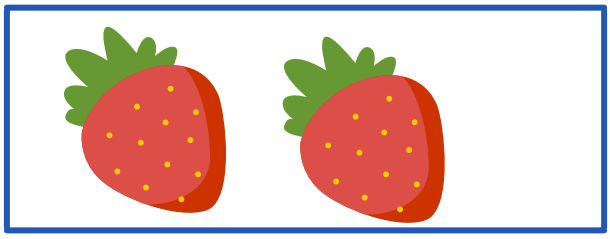

- 2 bütün çilek..... yarım çilek eder.
- 2 bütün çilek..... çeyrek çilek eder.

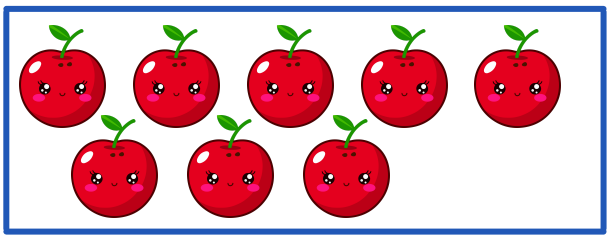

- 8 bütün kiraz..... yarım kiraz eder.
- 8 bütün kiraz..... çeyrek kiraz eder.

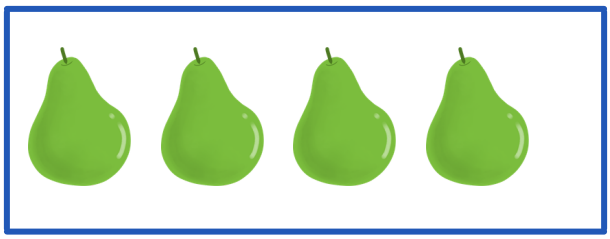

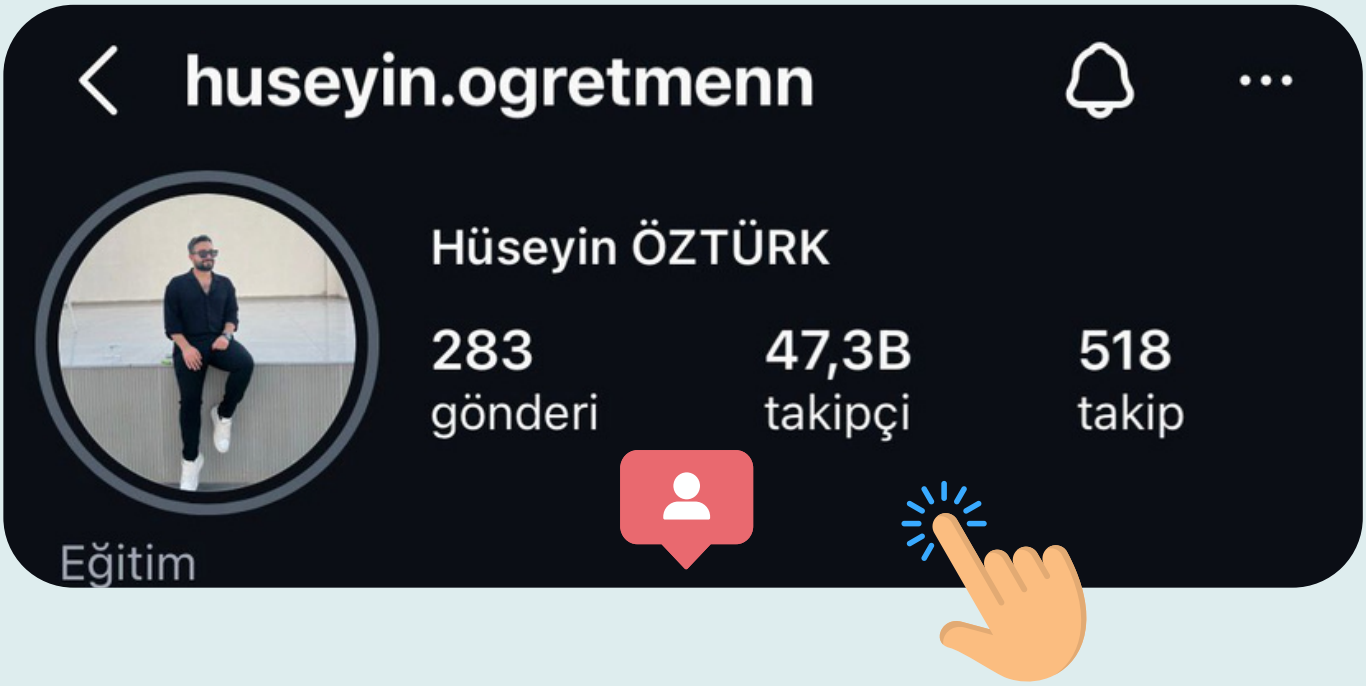

- 4 bütün armut ..... yarım armut eder.
- 4 bütün armut..... çeyrek armut eder.

Çalışmalarımı beğendiyseniz destek olmak için sayfamı takip etmeyi, beğenmeyi ve kaydetmeyi unutmayınız.

huseyin.ogretmenn

www.huseyinogretmenn.com